Date:

How useful is the Bayeux Tapestry to tell us about the events of 1066?

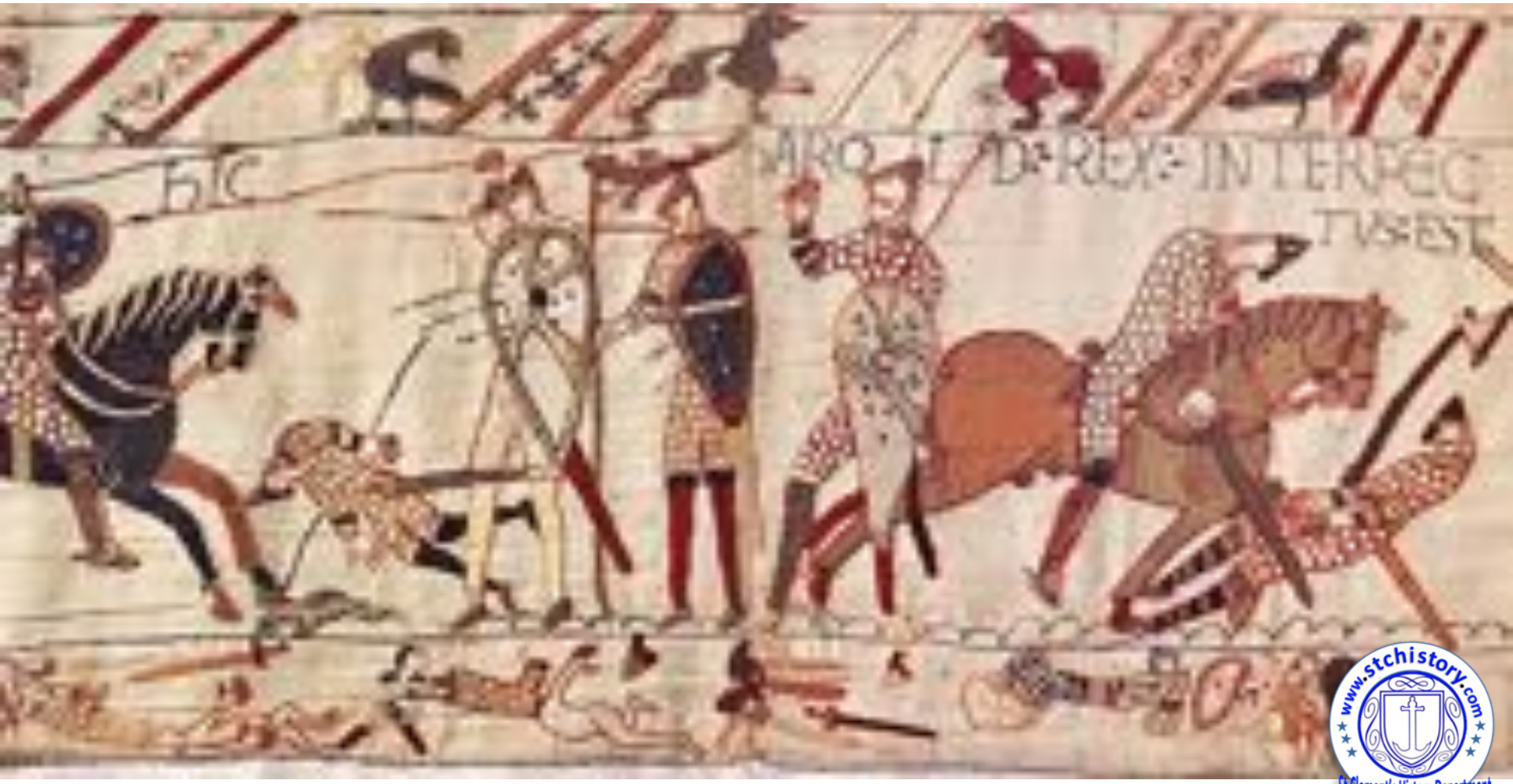

Bayeux: Place in Normandy where the famous tapestry was designed
Provenance: Part of a source that tells us who made it, when it was made and why it was made
Source: Something that provides us information about an event / topic, it can be from the time or after

www.stchistory.com
St Clement's History Department

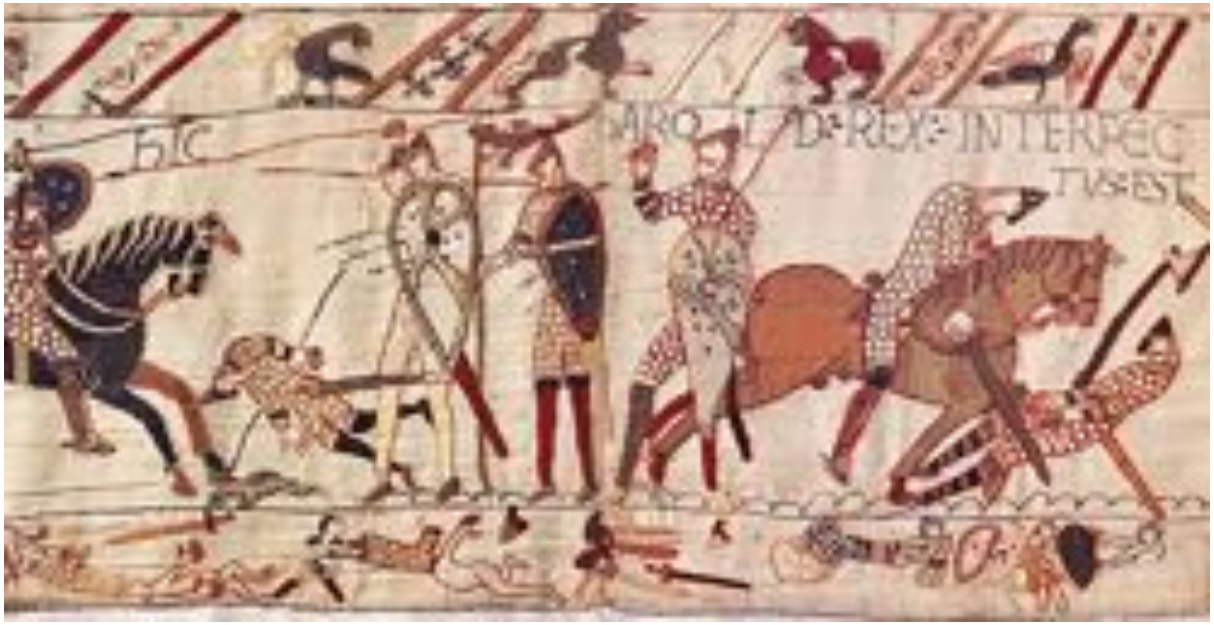

The Bayeux Tapestry was probably made for William's half brother, Odo, the Bishop of Bayeux. It is about 75 yards long and 20 inches high. Some say it was stitched in Kent, England in 1076, others say it was made in Bayeux, Normandy.

Either way it provides us with a very detailed interpretation of the events of 1066. Whether it is a Norman interpretation, or an English is up to you to decide…

www.stchistory.com
St Clement's History Department

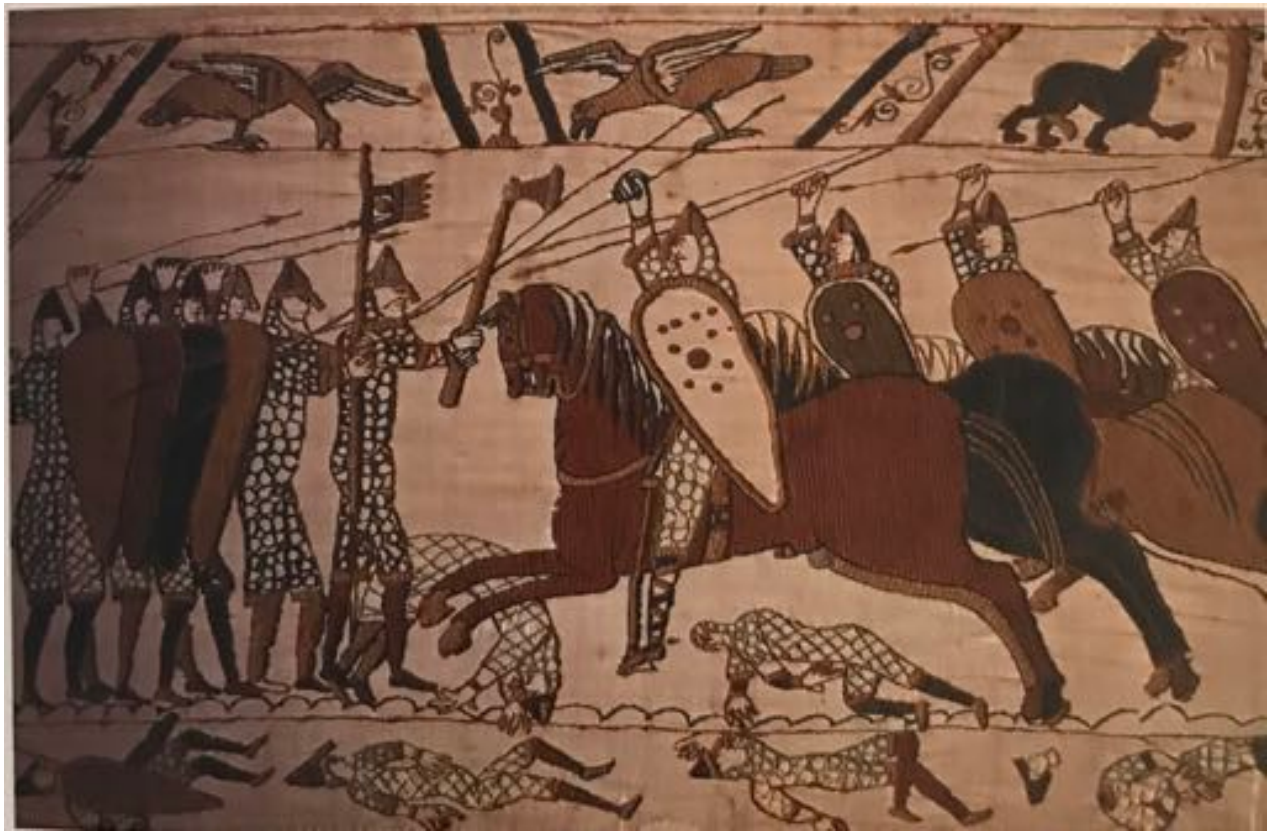

QUESTIONS: I'd like to know (5 W's)…

Annotate this section of the Bayeux Tapestry on your Evidence Frame, writing as much detail as you can within each frame.
Remember last lesson's skills to help…

INFERENCES: I can work out that…

INFORMATION: What does it tell me?

www.stchistory.com
St Clement's History Department

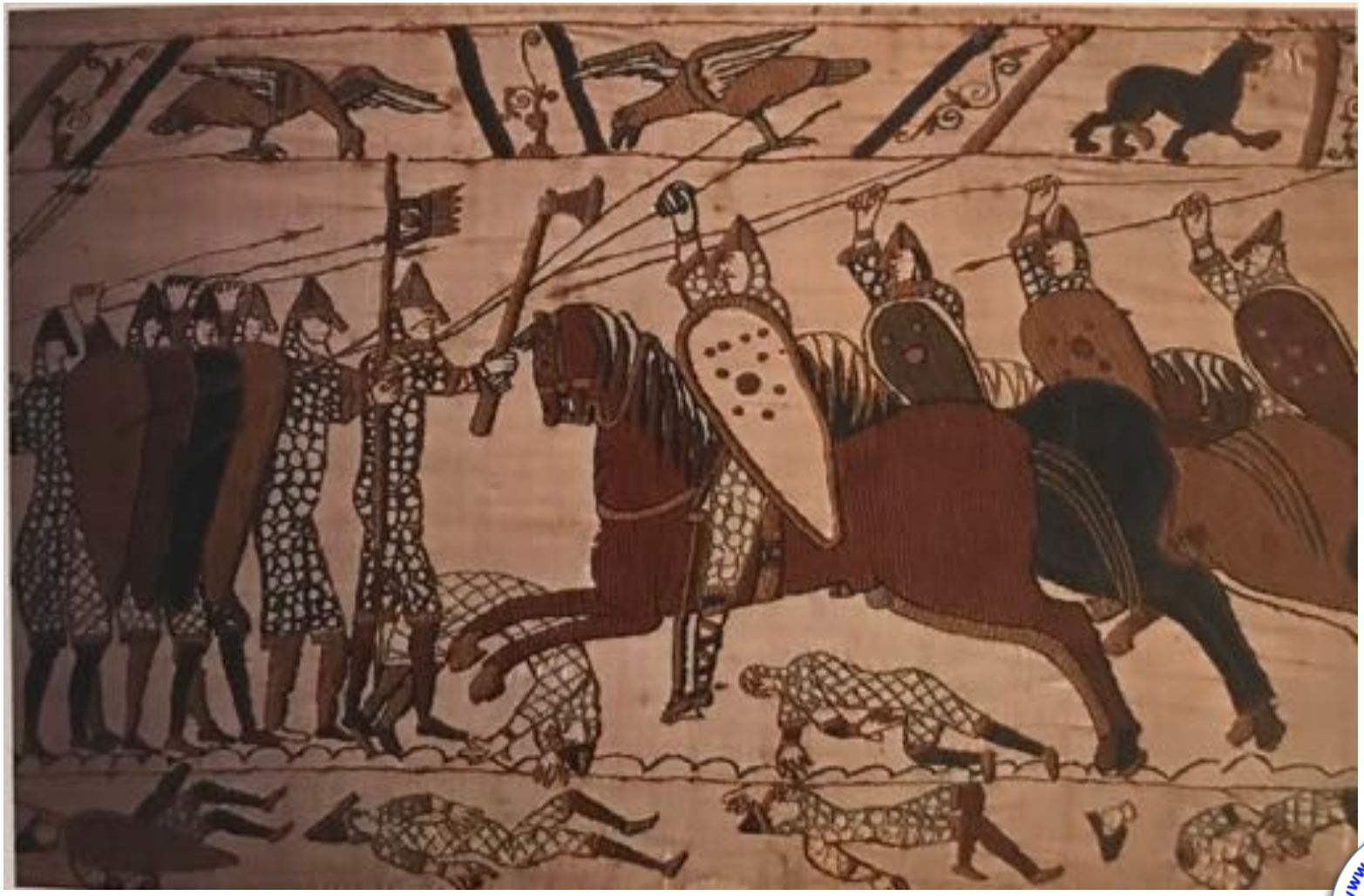

Share your ideas with your partner, particularly focusing on this question:

What does this picture tell you about the Battle of Hastings?

www.stchistory.com
St Clement's History Department

QUESTIONS: I'd like to know…

Which frame do you think the following should go into?

Did you get any of these already?

INFERENCES: I can work out that…

INFORMATION: What does it tell me?

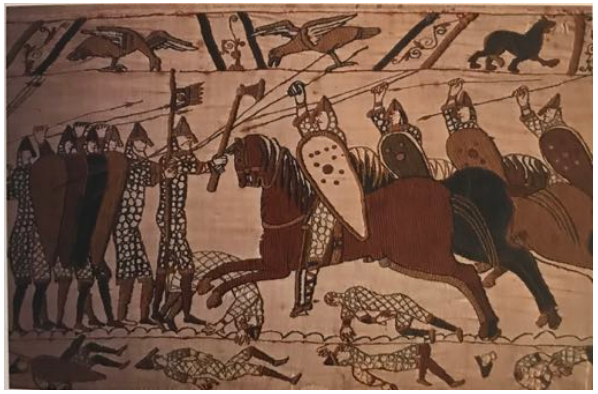

Who are the dead people? Are they Norman or English?

The soldiers were were trained

What is this flag for?

Soldiers wore helmets and a kind of armour

They had shields and fought with spears and axes

Did both sides have cavalry?

The soldiers were were trained

A lot of people were killed or wounded

This scene is quite late in the battle because there are so many dead

Some soldiers fought on horseback

What other weapons did they use?

www.stchistory.com
St Clement's History Department

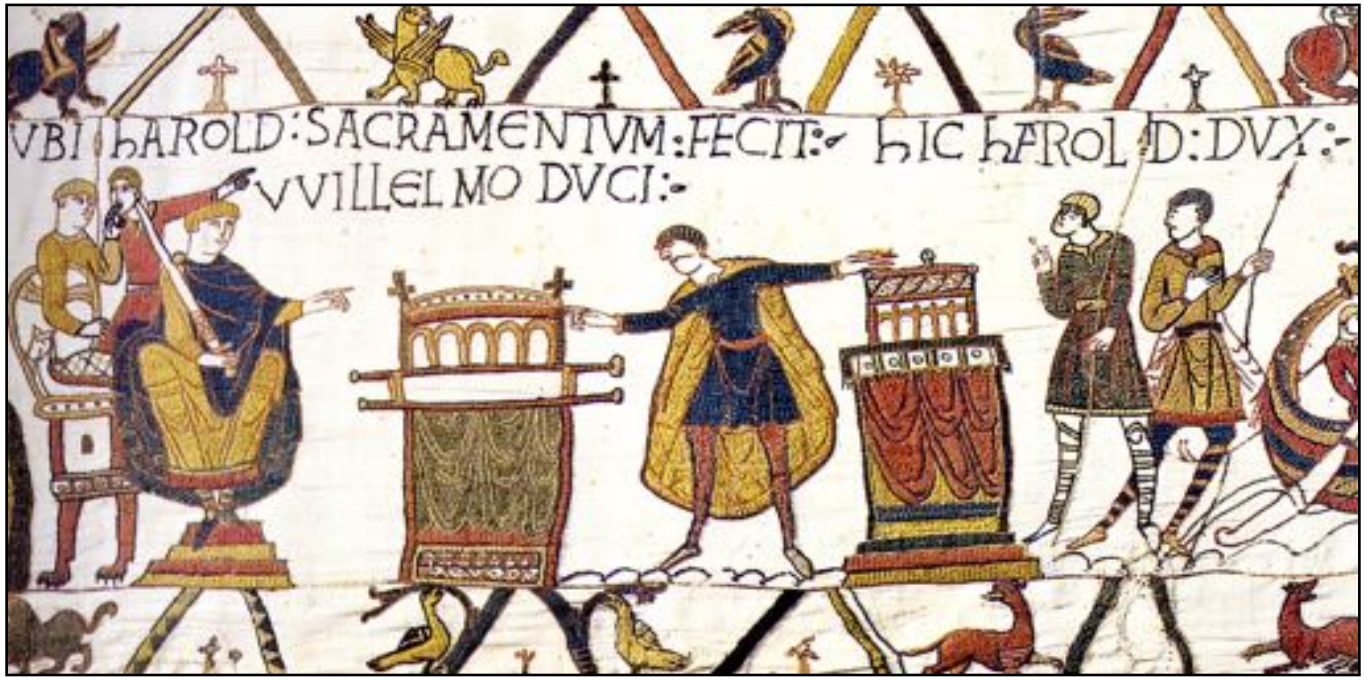

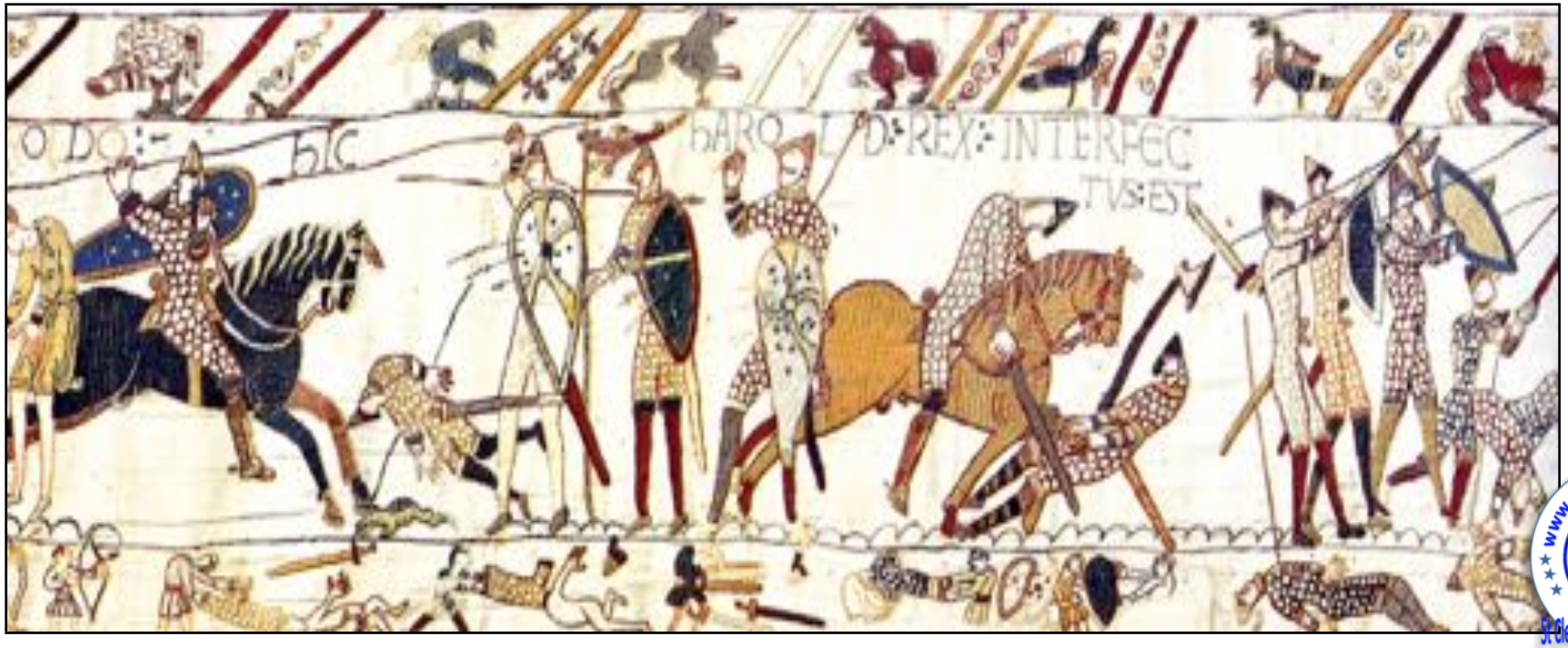

As we look through the following sections of the Bayeux Tapestry, try to work out what it is showing

www.stchistory.com
St Clement's History Department

As we look through the following sections of the Bayeux Tapestry, try to work out what it is showing

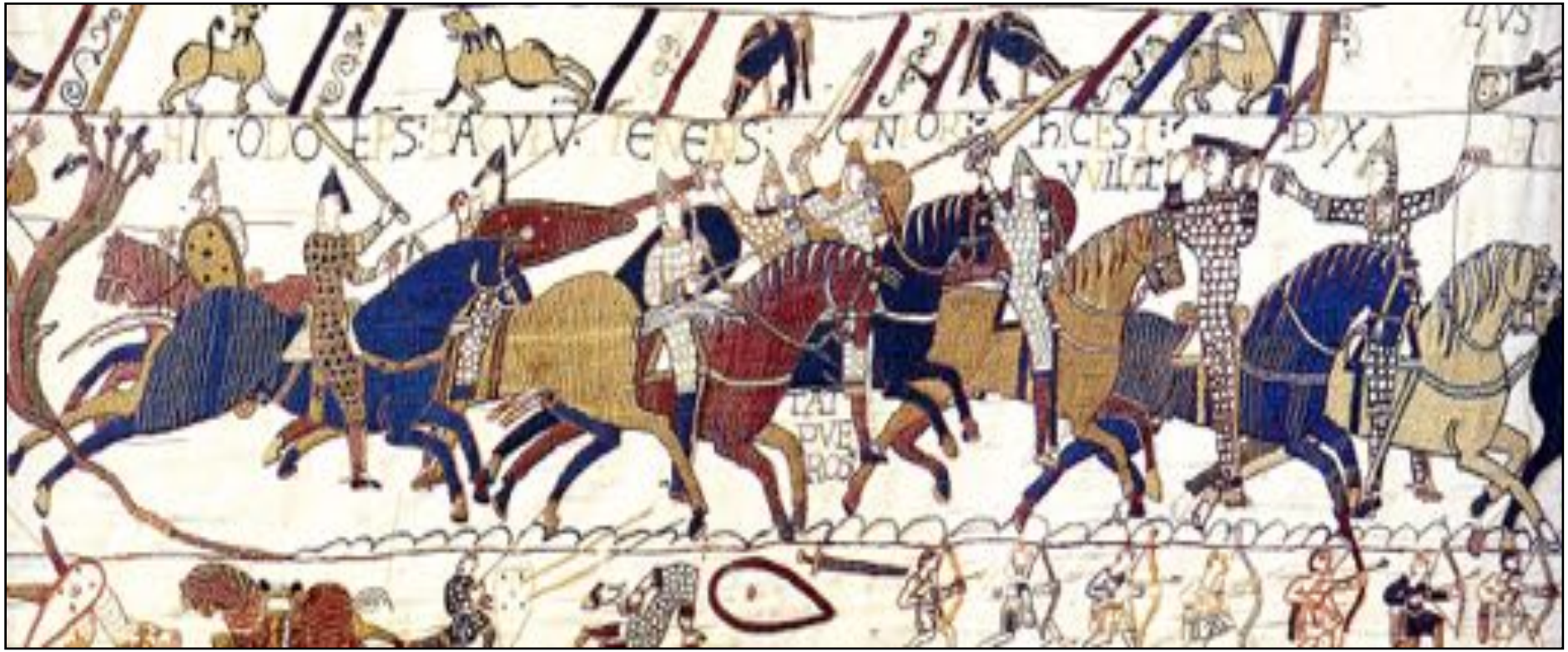

www.stchistory.com
St Clement's History Department

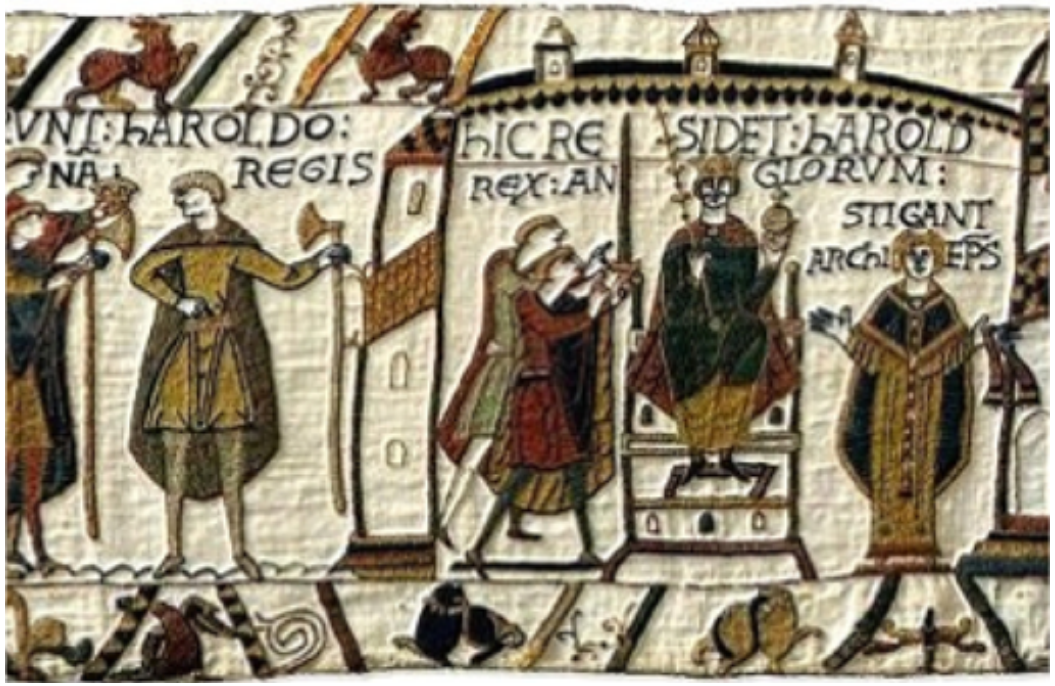

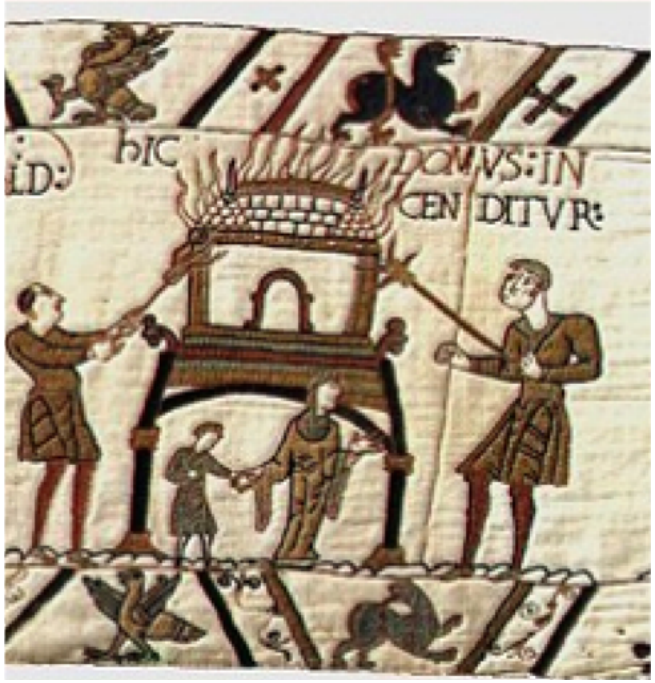

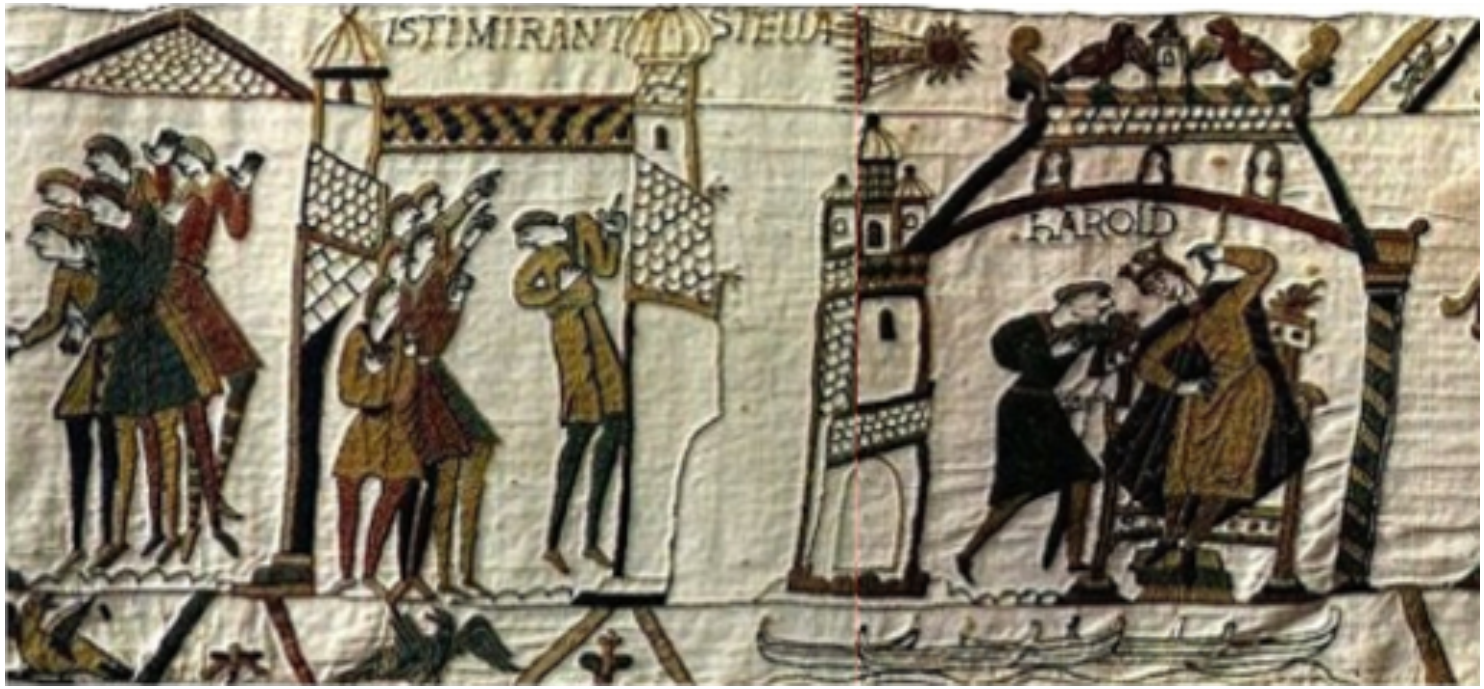

As we look through the following sections of the Bayeux Tapestry, try to work out what it is showing

www.stchistory.com
St Clement's History Department

Match up the captions to your images, when you're happy with your matching, stick them in your books:

Norman soldiers set fire to a house that they have captured

Harold is killed, apparently with an arrow in his eye

Harold is crowned king by Archbishop Stigand who had been told to stop carrying out services by the Pope

Harold swears an oath to support Duke William's claim to the English throne

Norman troops panic thinking William is dead. But William bravely rallies his troops and leads them on a charge

A comet is seen in the sky. It frightens people who think it is a sign of an invasion to come

Edward the confessor on his death bed, then his death

www.stchistory.com
St Clement's History Department

Which two pictures most suggest:

a) The tapestry is on the Norman side?

Image number [ ] suggests the tapestry is on the Norman side, because it shows…
Number [ ] also suggests the tapestry is on the Norman side as it shows…

b) The tapestry in on the English side?

Image number [ ] suggests the tapestry is on the English side, because it shows…
Number [ ] also suggests the tapestry is on the English side as it shows…

So, How useful is the Bayeux Tapestry to a historian learning about 1066? Write a paragraph explaining how it is useful, thinking about its provenance and its content (information).

See if you can explain why it is less useful as well, with clear evidence…

www.stchistory.com
St Clement's History Department